CTSC MATHS THINKER

QUESTION 1

Find the correct shape from the 3 possibilities

1.1

Faces: 8
Edges: 18
Vertices: 12

A.
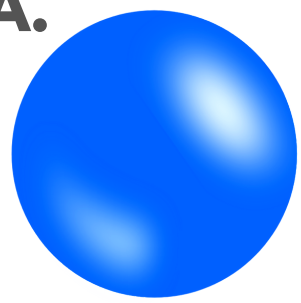

B.
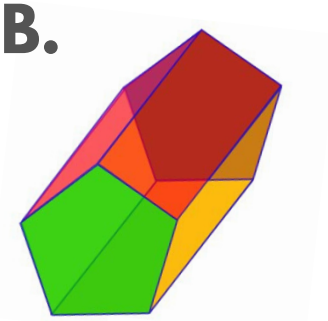

C.
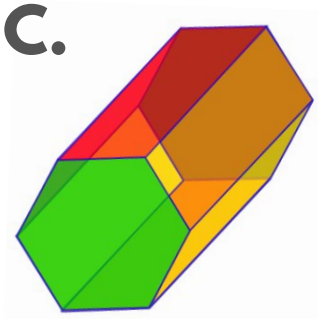

1.2

Faces: 5
Edges: 8
Vertices: 5

A.
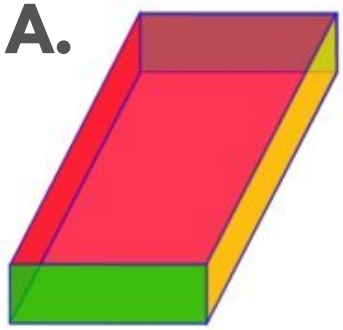

B.
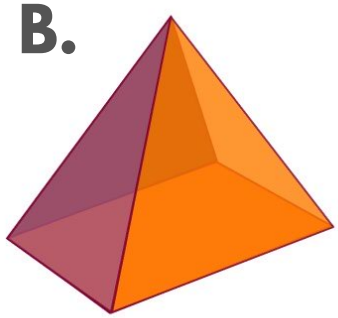

C.
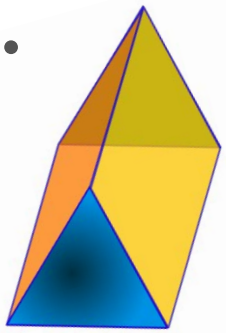

1.3

Faces: 6
Edges: 12
Vertices: 8

A.
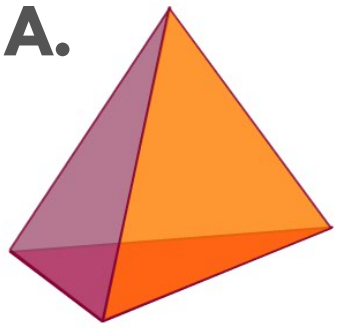

B.
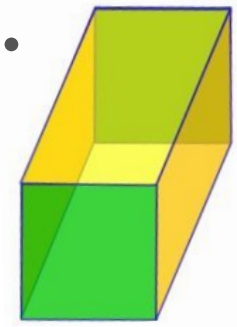

C.
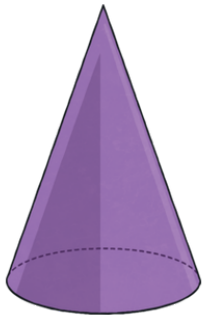

1.4

Faces: 7
Edges: 15
Vertices: 10

A.
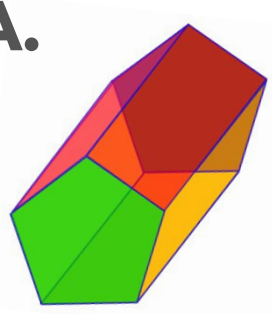

B.
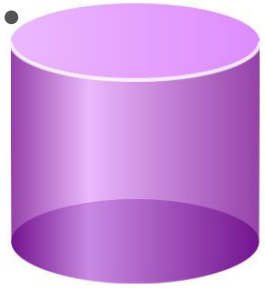

C.
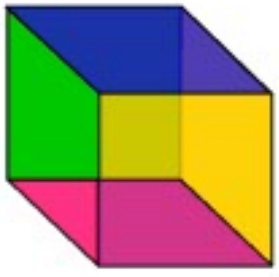

CTSC MATHS THINKER

Space & Shape - Grade 7

QUESTION 2

2.

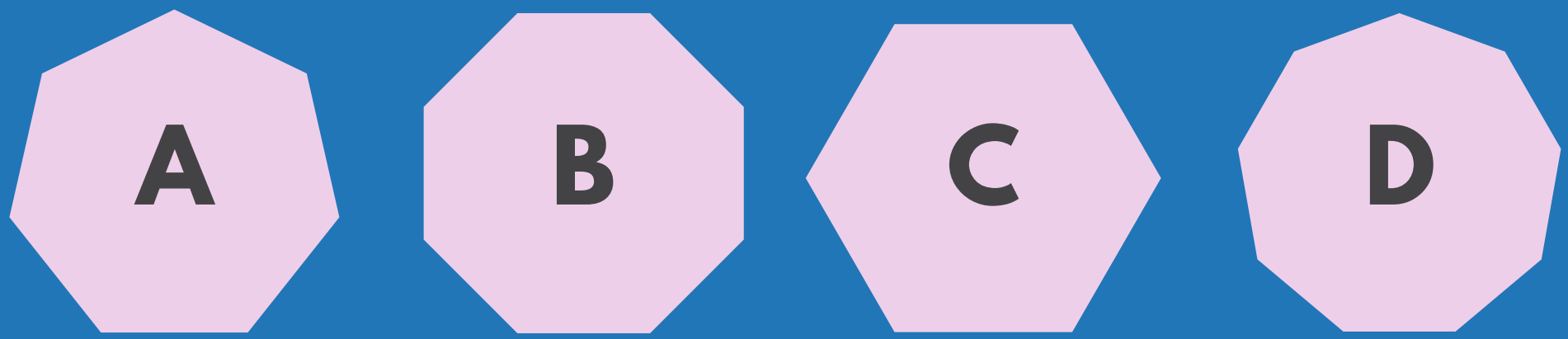

1 Which shape is a nonagon?

2.

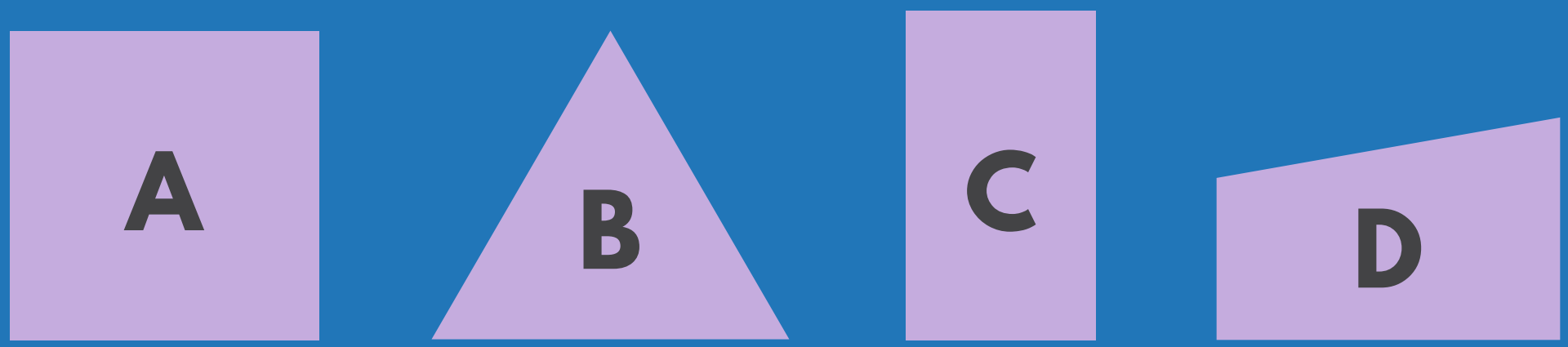

2 Which shape is not a quadrilateral?

CTSC MATHS THINKER

Space & Shape - Grade 7

QUESTION 2

2.

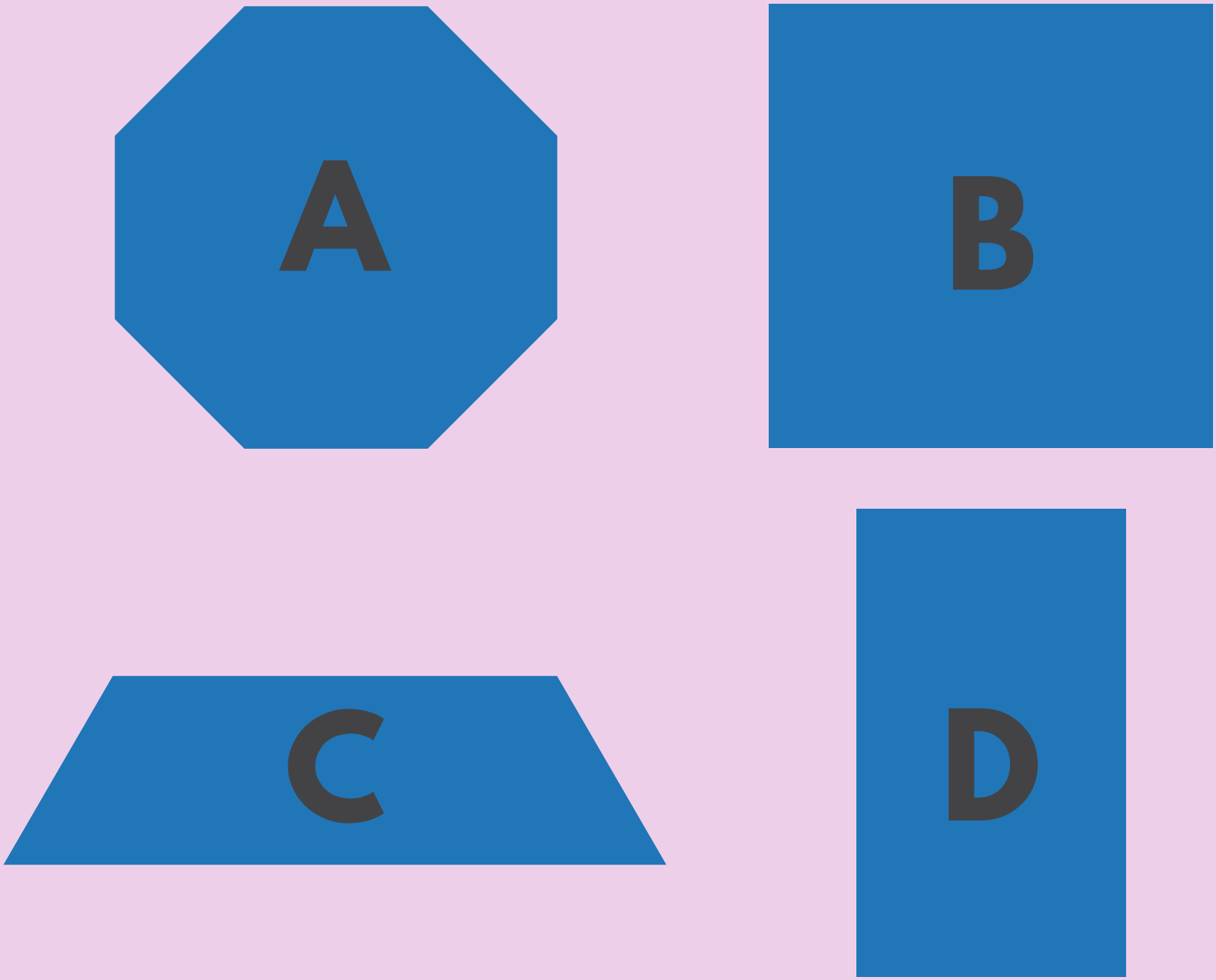

3 Which of these shapes has a single line of symmetry?

CTSC MATHS THINKER

Space & Shape - Grade 7

QUESTION 3

3.1 Which angle is a right angle?

A

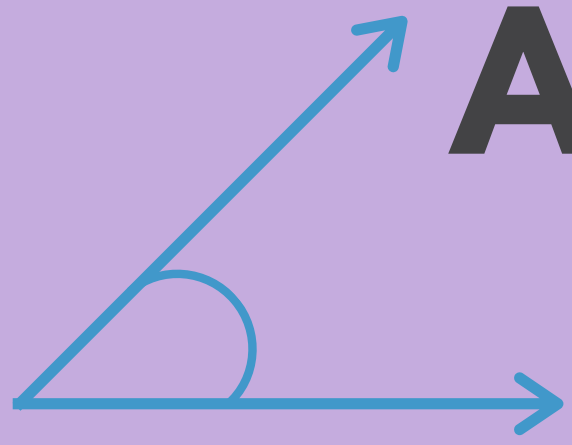

B

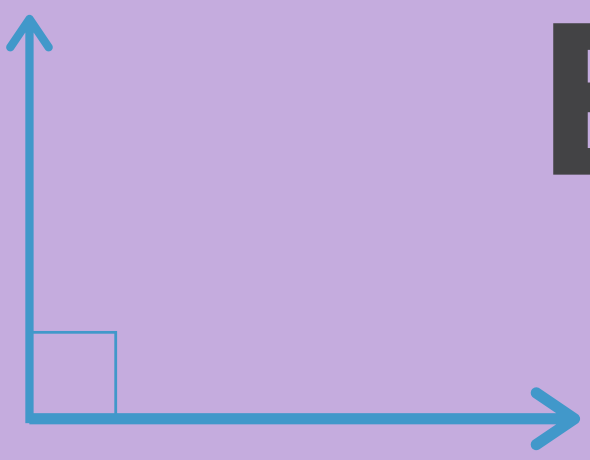

C

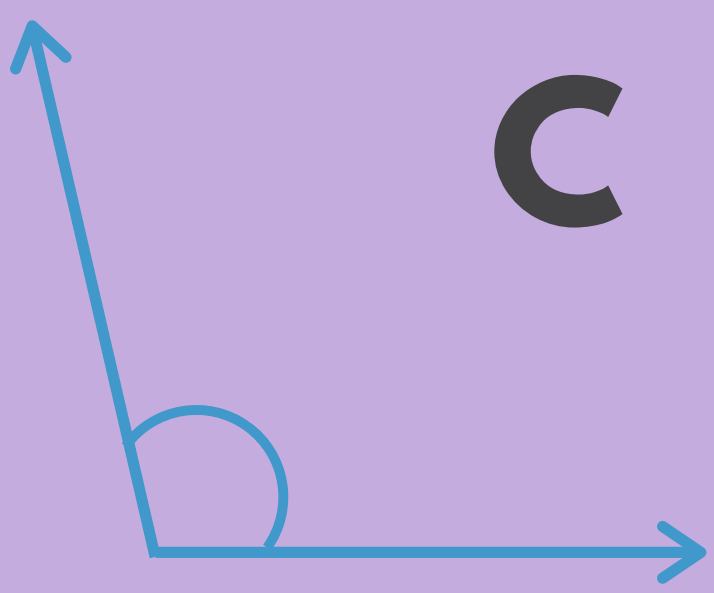

D

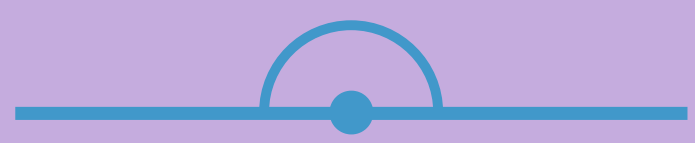

CTSC MATHS THINKER

Space & Shape - Grade 7

QUESTION 3

3.2 Which lines are not perpendicular?

A

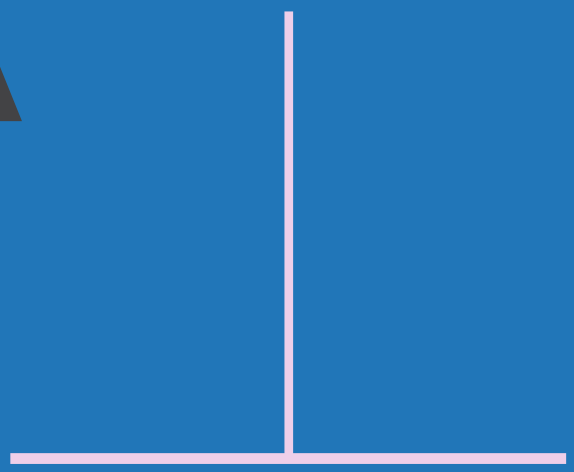

B

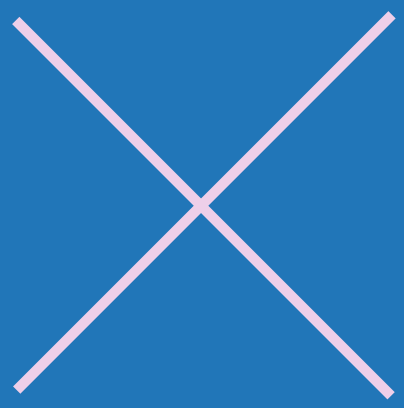

C

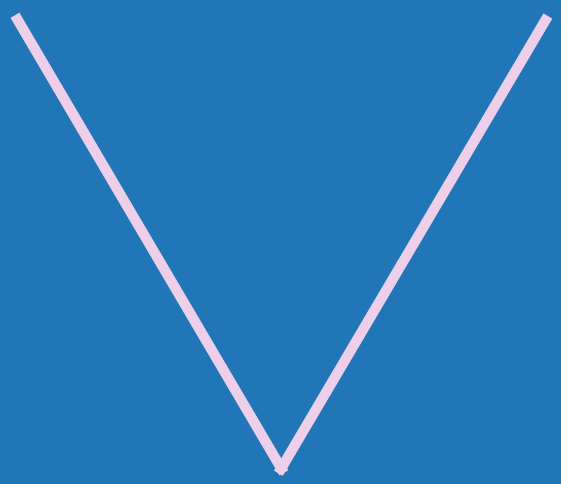

D

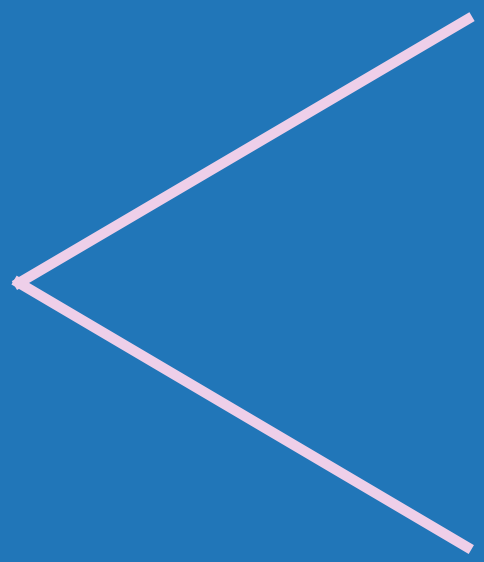

CTSC MATHS THINKER

Space & Shape - Grade 7

QUESTION 3

3.3 Which is the obtuse angle?

A

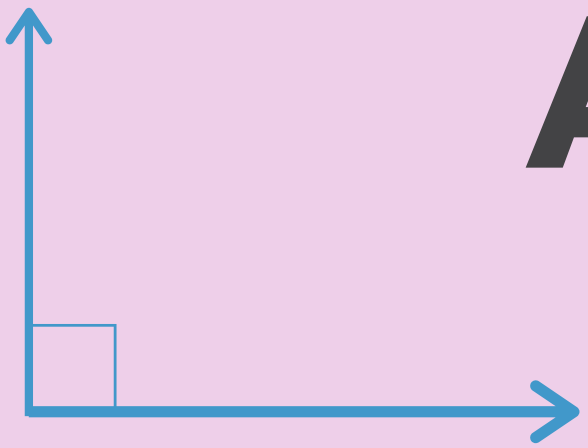

B

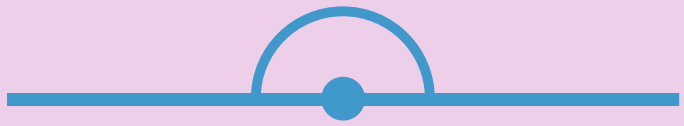

C

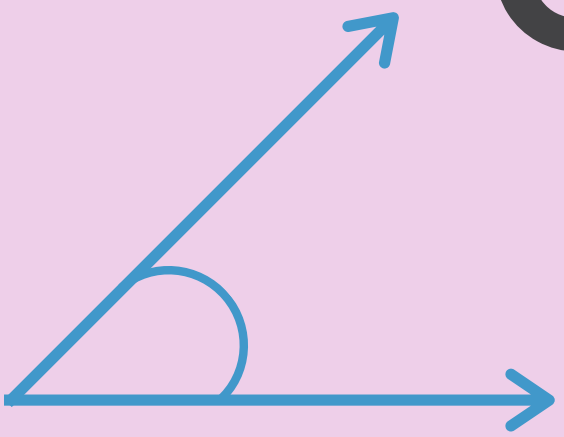

D

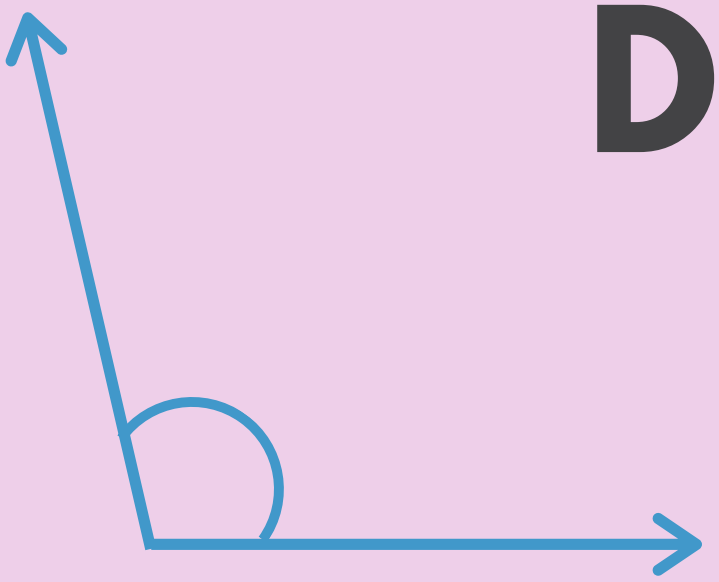